Summer Workout for Incoming 4th Graders

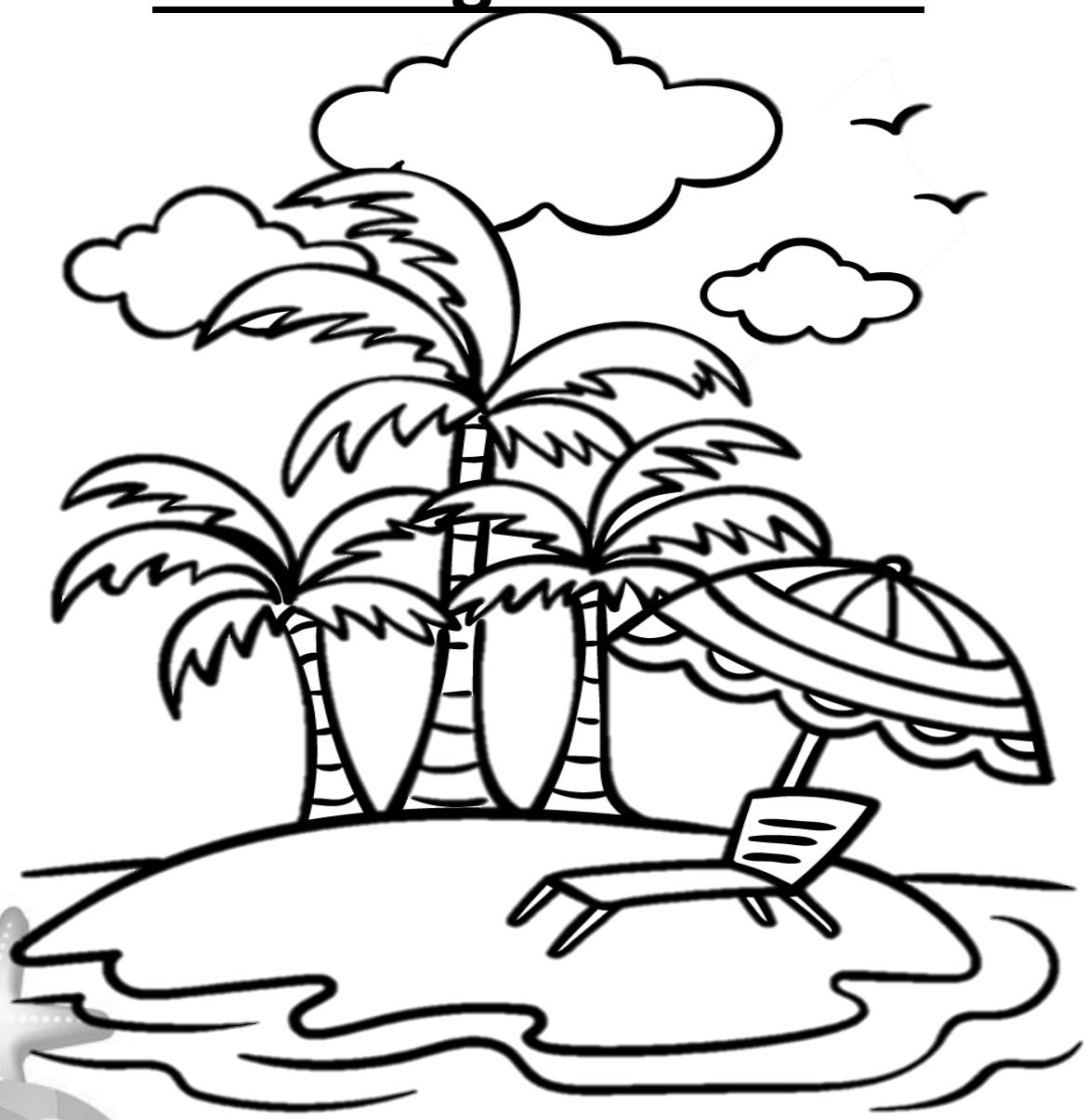

Name: _____

Extra Summer Practice

Fact Fluency Practice Sheets:

Addition Fact Fluency:
https://tinyurl.com/k2hku67s

Subtraction Fact Fluency:
https://tinyurl.com/38xmaz7e

Multiplication Fact Fluency:
https://tinyurl.com/4wzxbnwz

Division Fact Fluency:
https://tinyurl.com/32trk22m

Online Math Games and Resources:

https://tinyurl.com/43ra6dfm

Week 1

Add 271 + 828	Subtract 919 - 828	Write a multiplication sentence that matches the following addition sentence. 3 + 3 + 3 + 3 + 3
Draw an array for the following multiplication sentence: 5 x 4	Round 321 to the nearest hundreds place.	Compare using <, >, or = 4,302 ◯ 3,343
Aidan had 12 video games that are either action or sports games. He put them into 2 piles. Using the bar model below, how many sports games does he have? 12 Games 7 Action Games | ____ Sports Games	Who lived in the most states? 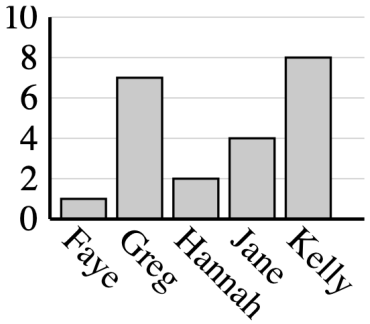 _____	Solve: 8 X 100 = _____

Week 2

Add 444 + 232	Subtract 838 - 222	Write a multiplication sentence that matches the following addition sentence. 2 + 2 + 2 + 2 + 2 + 2
Draw an array for the following multiplication sentence: 3 x 6	Round 832 to the nearest hundreds place.	Compare using <, >, or = 3,573 ◯ 3,673
Samantha had 30 water balloons. Some popped when she filled them up with water. How many water balloons did not pop? 30 Water Balloons 13 Water Balloons Popped ____ Water Balloons Did Not Pop	Who scored the least amount of points? 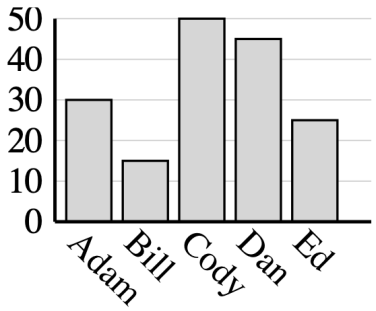 _____	Solve: 5 X 1,000 = _____

Week 3

Add 333 + 753	Subtract 900 - 672	Write a multiplication sentence that matches the following addition sentence. 1 + 1 + 1 + 1 + 1
Draw an array for the following multiplication sentence: 4 x 2	Round 342 to the tens place.	Compare using <, >, or = 2,333 ◯ 2,333
There were 25 animals at the zoo. 5 were penguins, 12 were gorillas, and the rest were giraffes. How many giraffes were there? 25 Animals 5 Penguins | 12 Gorillas | ____ Giraffes	Who scored the highest number of points? 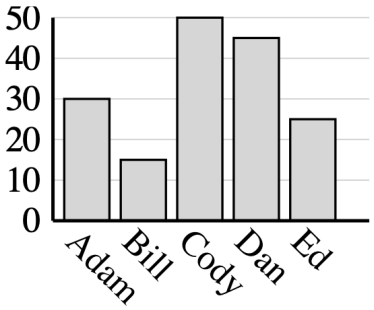 _____	Solve: 9 X 100 = _____

Week 4

Add

833
+ 753

Subtract

878
- 672

Write a multiplication sentence that matches the following addition sentence.

4 + 4 + 4 + 4 + 4

Draw an array for the following multiplication sentence: 3 x 3

Round 822 to the nearest hundreds place.

Compare using <, >, or =

4,332 ◯ 4,333

There were 40 M&M's in a bag. 10 were brown, 15 were yellow, and the rest were blue. How many M&M's were blue?

40 M&M's		
10 Brown	15 Yellow	____ Blue

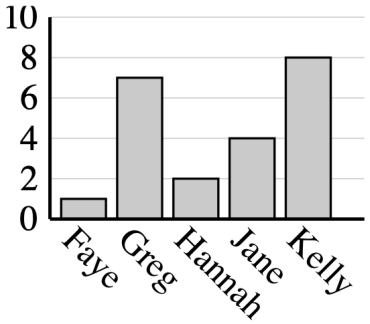

Who lived in the least number of states?

_____

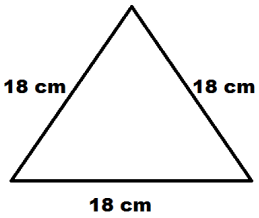

Find the perimeter of the following figure.

Week 5

Add 2,432 + 1,726	Subtract 700 - 555	Write an addition sentence that matches the following multiplication sentence. 2 X 5
What multiplication sentence does this array represent? 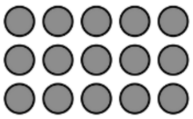	Round 758 to the nearest hundreds place.	Compare using <, >, or = 8,882 ◯ 12,111
There were 21 marshmallows in three bags. The first bag had 2, the second bag had 10, and the third bag had the rest of the marshmallows. How many marshmallows were in the third bag? 21 Marshmallows 2 Marsh-mallows / 10 Marsh-mallows / ____ Marsh-mallows	Identify what fraction is shaded. 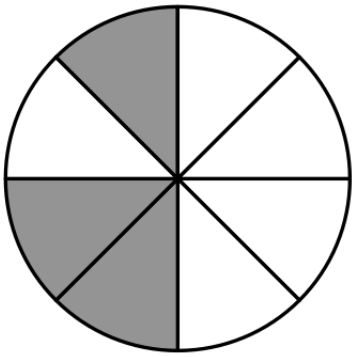	Identify what fraction is shaded. 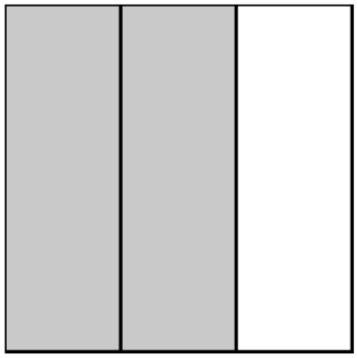

Week 6

Add 432 + 726	Subtract 410 - 325	Write an addition sentence that matches the following multiplication sentence. 4 X 3
What multiplication sentence does this array represent? 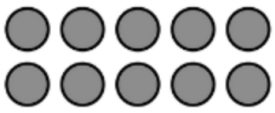	Round 758 to the nearest tens place.	Compare using <, >, or = 8,111 ◯ 8,999
There were 50 cookies in a package. They were placed on three plates. There were 12 on one plate and 20 on a second plate. How many were on the third plate? 50 Cookies 12 Cookies | 20 Cookies | ____ Cookies	Find the perimeter of the following figure. 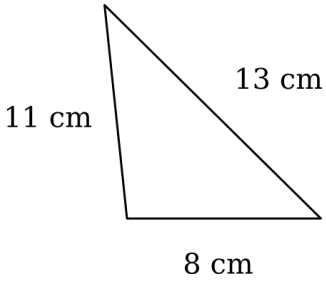	How would you say this fraction? 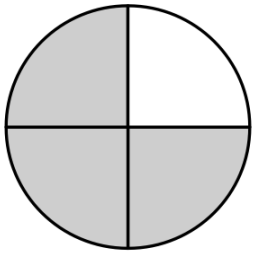 A. four-fourths B. two-halves C. three-fourths

Week 7

Add 708 + 453	Subtract 308 - 115	Write a multiplication sentence that matches the following addition sentence. 9 + 9 + 9 + 9 + 9
Draw an array that shows 5 X 4	Round 912 to the nearest hundreds place.	Compare using <, >, or = 8,898 ◯ 8,988
Circle all quadrilaterals. 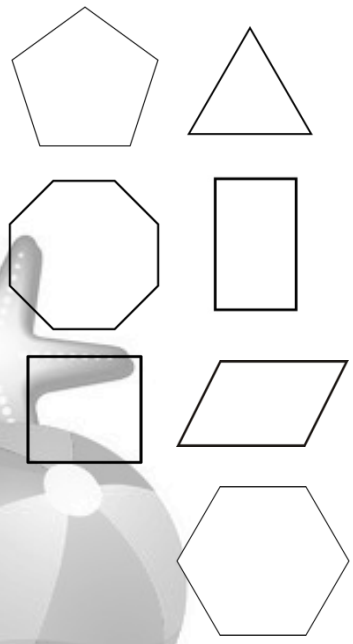	Find the perimeter of the following figure. 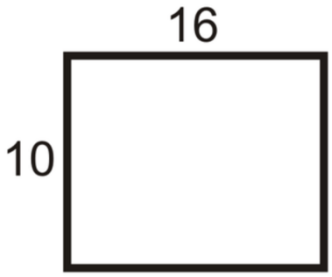	How would you say this fraction? 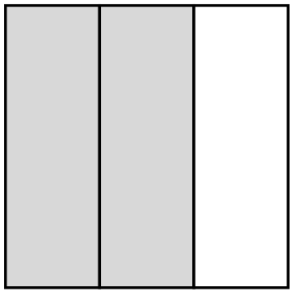 A. two-quarters B. one-fourth C. two-thirds

Week 8

Add 524 + 827	Subtract 909 - 545	Find the missing number 623 + ____ 957
Fill in the missing number. 16÷8 = _____ _____×8 = 16	Round 444 to the nearest hundreds place.	Which clock shows 4:45? A. 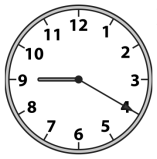 B. 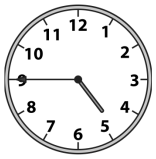
Circle the pentagon. 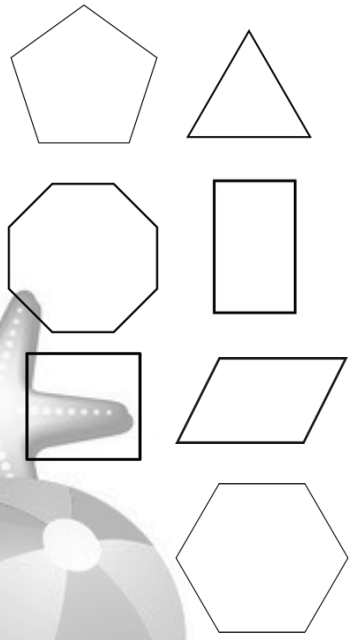	Find the perimeter of the following figure. 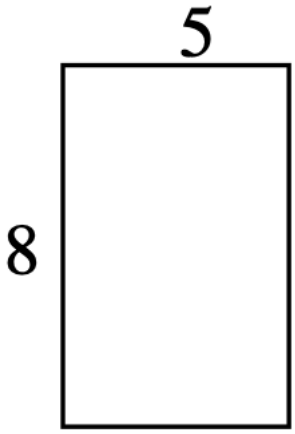	What fraction of these shapes are squares? 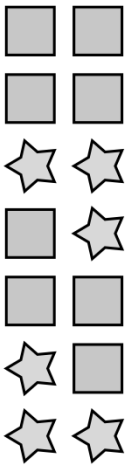