Summer Workout for Incoming 6th Graders

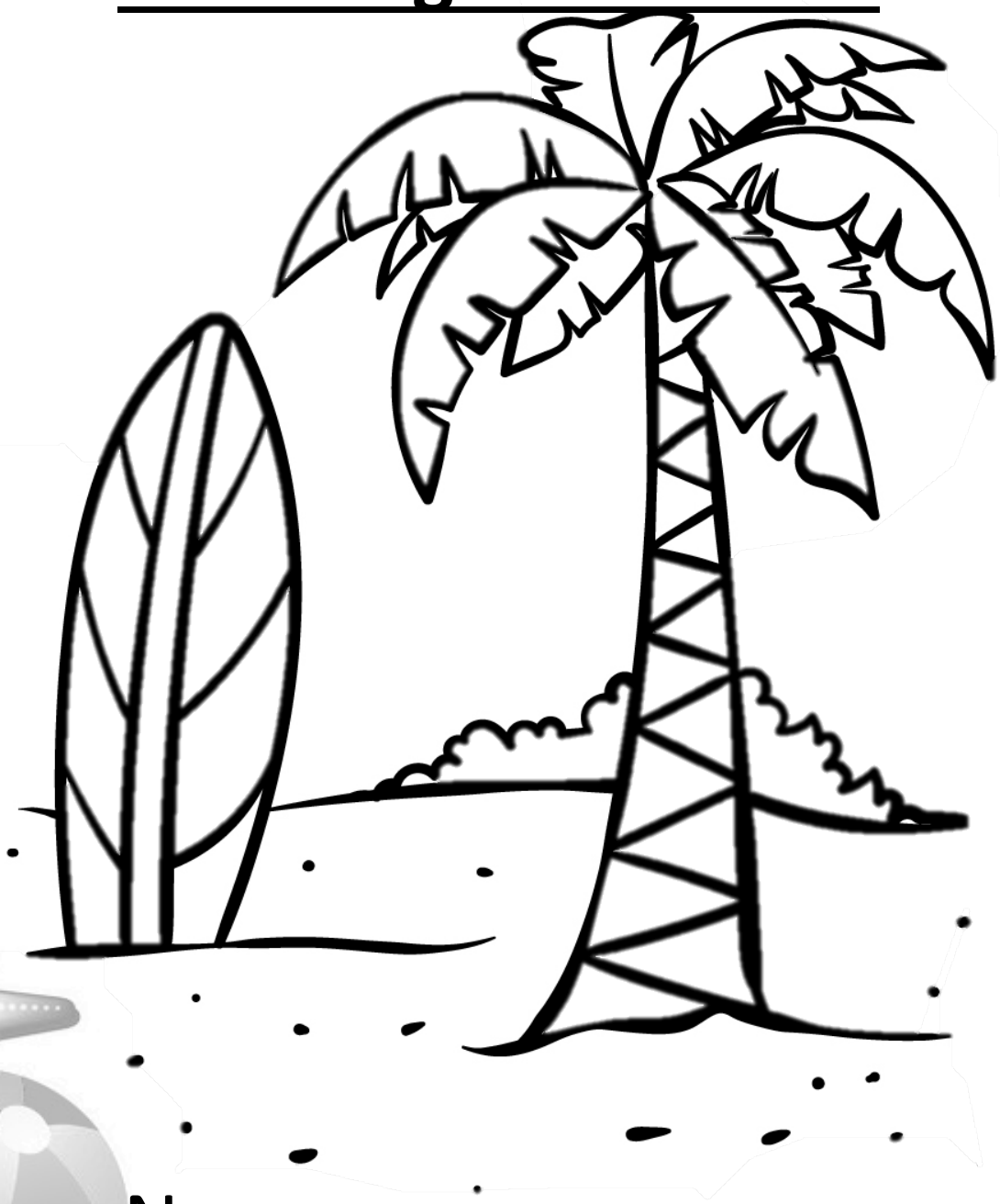

Name: _____

Extra Summer Practice

Fact Fluency Practice Sheets:

Addition Fact Fluency:
https://tinyurl.com/k2hku67s

Subtraction Fact Fluency:
https://tinyurl.com/38xmaz7e

Multiplication Fact Fluency:
https://tinyurl.com/4wzxbnwz

Division Fact Fluency:
https://tinyurl.com/32trk22m

Online Math Games and Resources:

https://tinyurl.com/43ra6dfm

Week 1

Add 875,542 + 44,828	Subtract 564,819 - 43,765	Multiply 654 x 5
Divide 255 ÷ 5	How is the number 14.54 read? A. fourteen and forty-five tenths B. fourteen and forty-five hundredths. C. fourteen and fifty-four thousandths D. fourteen and fifty-four hundredths	Compare using <, >, or = 454,302 ◯ 543,343
Solve using order of operations: (81 – 21) ÷ 5 x 4	Find the area and perimeter of the following: 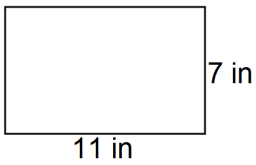 	$\frac{2}{9} + \frac{5}{9} =$

Week 2

Add 6,352.43 + 877.43	Subtract 5,432.35 - 437.66	Multiply 6.54 x 5
Divide 3,298 ÷ 3	How is the number 32.33 read? A. thirty-two and thirty-three tenths B. thirty-two and thirty-three hundredths C. thirty two and thirty-three thousandths D. thirty- two and thirty-three	Compare using <, >, or = 5,430.2 ◯ 5,433.43
Solve using order of operations: (100 ÷ 2) ÷ 5 x 5	Find the area and perimeter of the following: 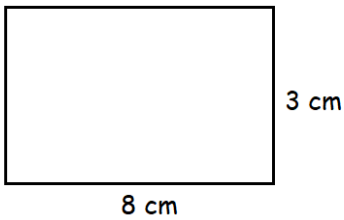 	$\frac{1}{2} + \frac{1}{3} =$

Week 3

Add 4,658.88 + 4,999.65	Subtract 45,556.65 - 3,276.76	Multiply 5.56 x 45
Divide 4,765 ÷ 5	Identify the fraction and decimal 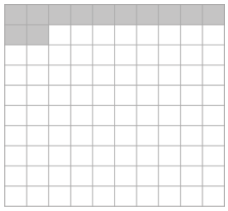	Compare using <, >, or = 5,430.2 ◯ 543.02
Solve using order of operations: (100 x 2) ÷ 5 x 5	Find the area and perimeter of the following: 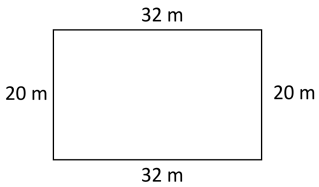	$\frac{1}{3} + \frac{1}{4} =$

Week 4

Add 8,432.8 + 3,765.43	Subtract 82,649.54 - 6,352.99	Multiply 4.44 x 44
Divide 5,543 ÷ 3	Write as a mixed number 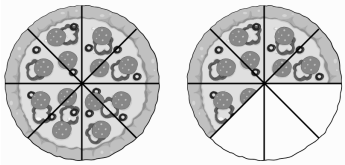	Compare using <, >, or = 8,372.2 ◯ 999.99
Solve using order of operations: $(10 \times 2)^2 \div 5 + 5$	Find the area and perimeter of the following: 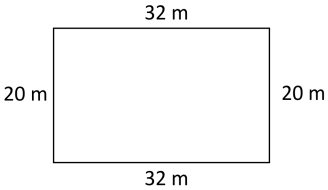	$\frac{4}{9} - \frac{1}{6}$

Week 5

Add 657.725 + 234.321	Subtract 89,994.33 - 45,655.44	Multiply 5.65 x 75
Divide 7,654 ÷ 6	Write as an improper fraction 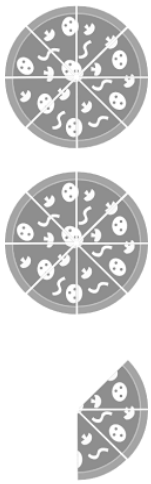	Compare using <, >, or = 443.22 ◯ 99.999
Solve using order of operations: 10^2 x 4 ÷ 8 + 5	List the factors of 24	List 5 multiples of 4

Week 6

Add 343.22 + 367.879	Subtract 55,453.2 - 54,769.98	Multiply 98.7 x 3.5
Divide 465.5 ÷ 5	Write the following number: eight and five hundredths	Compare using <, >, or = $3^2 + 5$ ◯ $10 + 2^2$
Solve using order of operations: $10^2 - 4 \times 5 + (6 \times 2)$	List the factors of 16	List 5 multiples of 7

Week 7

List type of figure that is pictured 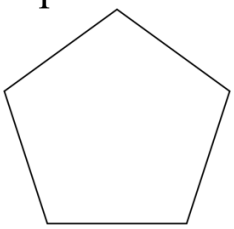	List type of figure that is pictured 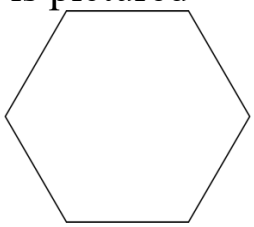	Multiply 332.5 x 2.6
Divide 363.2 ÷ 4	Write the following number: twenty-seven and fifteen hundredths	Compare using <, >, or = $5^2 + 2^2$ ◯ 6 x 5
Solve using order of operations: $8^2 - 8 \times 5 + (5 \times 2)^2$	List the factors of 28	List 5 multiples of 9

Week 8

List type of figure that is pictured 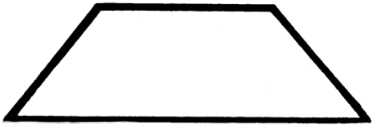	List type of figure that is pictured 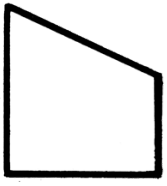	Multiply $\begin{array}{r} 76.53 \\ \underline{\times\ \ 4.5} \end{array}$
Divide $45.35 \div 5$	Write the following number: one hundred fifty-three and seven hundredths	Compare using <, >, or = $y = 5$ $5 \times y + 5 \bigcirc 6 \times y$
Solve using order of operations: $(8 \div 4)^2 \times 5 + (4 \times 3)^2$	List the factors of 42	List 5 multiples of 6